# Experiment No.7

## Characteristics of Bipolar Junction

## Object

The purpose of this experiment is to determine and graph the input and output characteristics of a bipolar junction transistor (BJT) in the common emitter configuration, and to measure its h-parameters at a given DC bias point.

## Required Parts and Equipment's

1. Electronic Test Board. (M90)
2. Dual DC Power Supply.
3. Digital Multi-meters.
4. NPN Transistors (BC337).
5. Resistors 33kΩ,120Ω
6. Leads and Wires.

## Theory

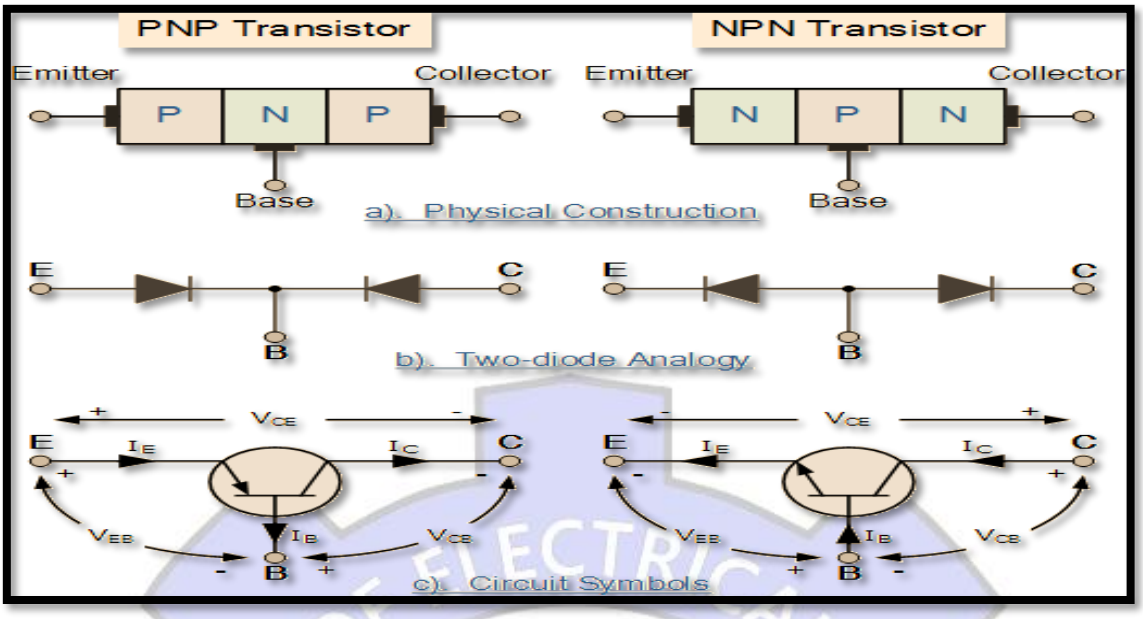

Figure 1: Types of BJT Transistors

A bipolar junction transistor (BJT) is a three-terminal device capable of amplifying a small AC signal. The three terminals are called the base, emitter, the collector. BJTs consist of a very thin base material sandwiched between two of the opposite type materials. Bipolar transistors are available in two forms, either NPN or PNP. The middle letter indicates the type of material used for the base, while the outer letters indicate the emitter and collector terminals. The emitter is heavily doped, the base is lightly doped, and the collector is intermediately doped. Fig.1 shows BJT transistor construction and symbols.

As shown in Fig.1, two P-N junctions are formed when a transistor is made, the junction between the base and emitter, and the junction between the base and collector. These two junctions form two diodes, the emitter-base diode and the collector-base diode.

There are three configurations in connecting the BJT depending on which of the three terminals is used as the common terminal. These configurations are the common emitter (CE), the common base (CB), and the common collector (CC).

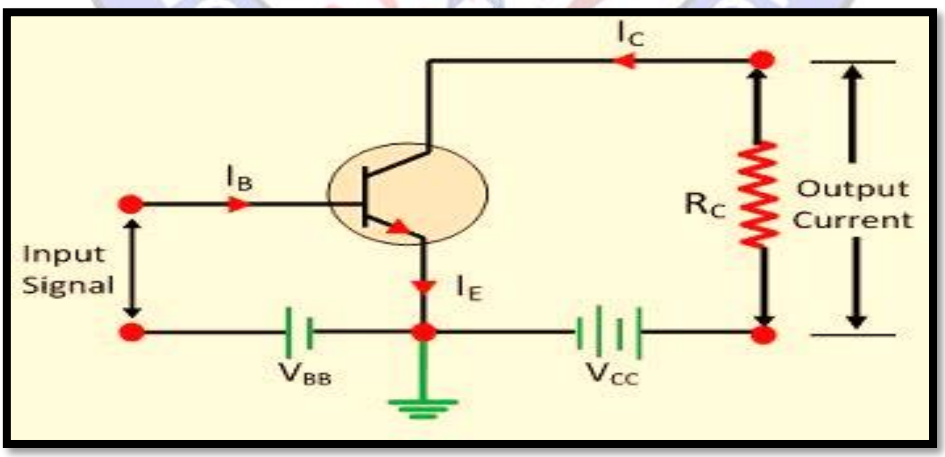

Figure 2: Common Emitter Transistor Configuration

Common emitter configuration is most effective because of its high current gain, high voltage gain and power gain. In common emitter configuration, emitter terminal is made common to both input and output circuits as shown in Fig.2. Input junction (Emitter-Base Junction) is forward biased and output junction (Collector-Base Junction) is reverse biased so that the input junction is having low resistance (since it is forward biased) and the output junction is having high resistance (since it is reverse biased).

Bipolar transistors are primarily current amplifiers. In the CE configuration, a small base current is amplified to a larger current in the collector circuit. The

ratio of the DC collector current $I_C$ to the DC base current $I_B$is called the DC beta ($\beta_{dc}$) of the transistor. Thus:

$$\beta_{dc} = \frac{I_C}{I_B}$$

Typical values of $\beta_{dc}$ range from 20 to 250 or higher. $\beta_{dc}$ is usually designated as $h_{FE}$in transistor datasheets. Hence:

$$h_{FE}=\beta_{dc}$$

Another useful parameter in bipolar transistors is the DC alpha ($\alpha_{dc}$). It is defined as the ratio of the DC collector current $I_C$ to the DC emitter current $I_E$. Thus:

$$\alpha_{dc} = \frac{I_C}{I_E}$$

Typically, values of αdc range from 0.95 to 0.99, but αdc is always less than 1.

- **Common Emitter Input and Output Characteristics**

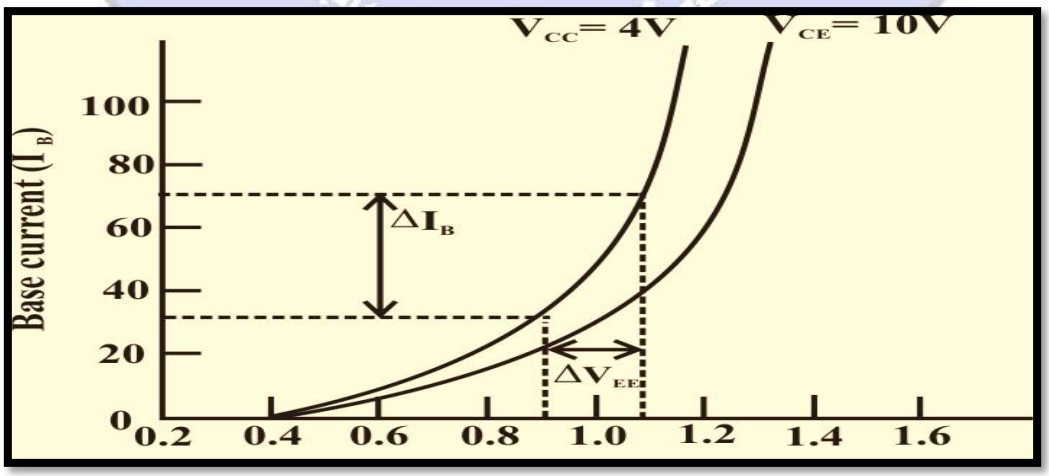

Figure 3: Typical Input Characteristics of a Silicon NPN Transistor in the Common Emitter Configuration

Two sets of characteristics are necessary to describe fully the behavior of the common emitter configuration: the input (or base) characteristics, and the output (or collector) characteristics. Input characteristics of a transistor are curves showing the variation of input (base) current IB as a function of input (base-emitter) voltage $V_{BE}$, when the output (collector-emitter) voltage VCE is kept constant. Fig.3 depicts the input characteristics for a typical transistor.

As shown from Fig.3, the input characteristics are similar to that of a forward-biased diode since the emitter-base junction is forward-biased. Note also the slight shift in the curves when increasing $V_{CE}$.

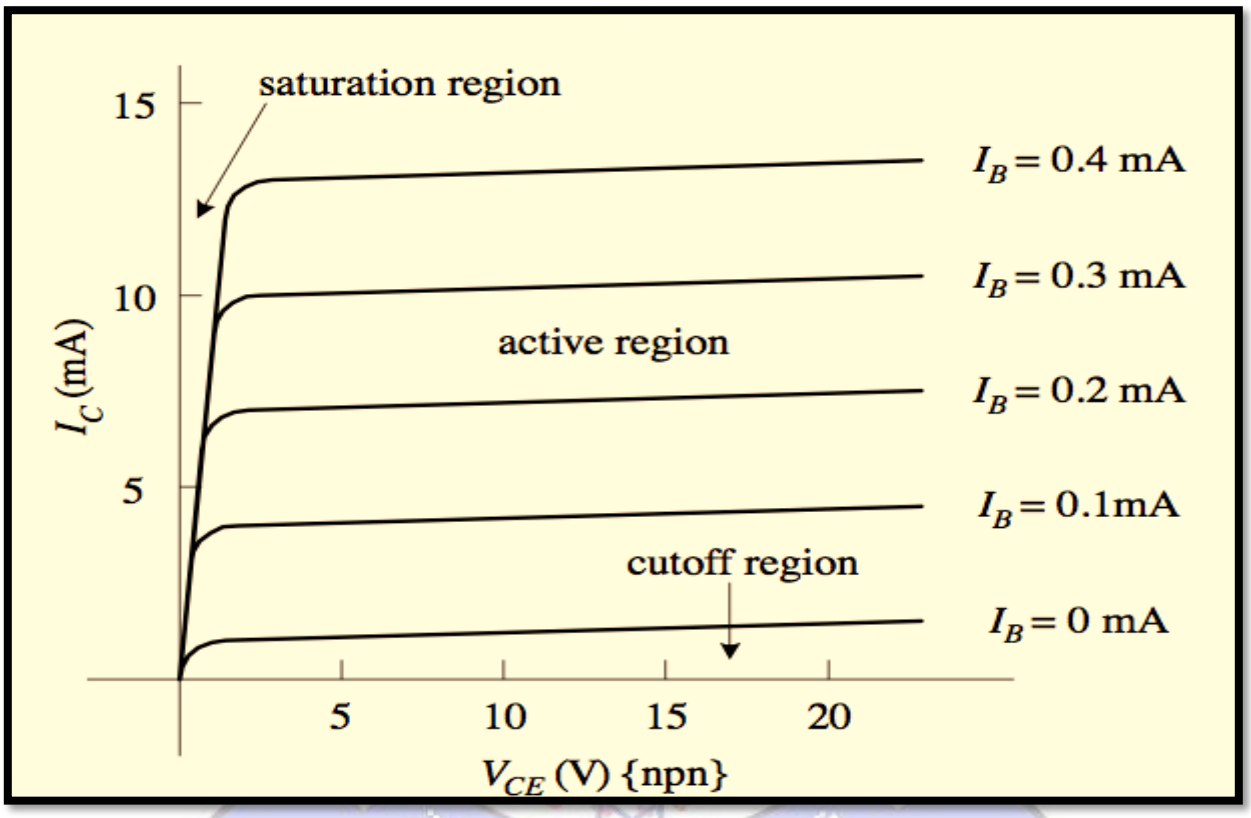

Figure 4: Typical Output Characteristics of a Silicon NPN Transistor in the Common Emitter Configuration

Output characteristics of a transistor are curves showing the variation of the output current $I_C$ as a function of output voltage $V_{CE}$, when the input current $I_B$ is kept constant. Fig.4 depicts the output characteristics for a typical transistor.

As shown from Fig.4, for very small values of $V_{CE}$ the collector-base junction is forward biased and the transistor is in the saturation region. In this portion of the curves, $I_C$ is increased linearly with $V_{CE}$. As $V_{CE}$ increases, the collector-base junction becomes reverse-biased and the transistor goes into the active region. In this portion of the curves, $I_C$ remains essentially constant (for a given value of $I_B$) as $V_{CE}$ continues to increase. Actually, $I_C$ increases very slightly as $V_{CE}$ increases due to widening of the collector-base depletion region. For this portion of the characteristic curves, the value of $I_C$ is only determined by the expression:

$$I_C = \beta_{dc} I_B$$

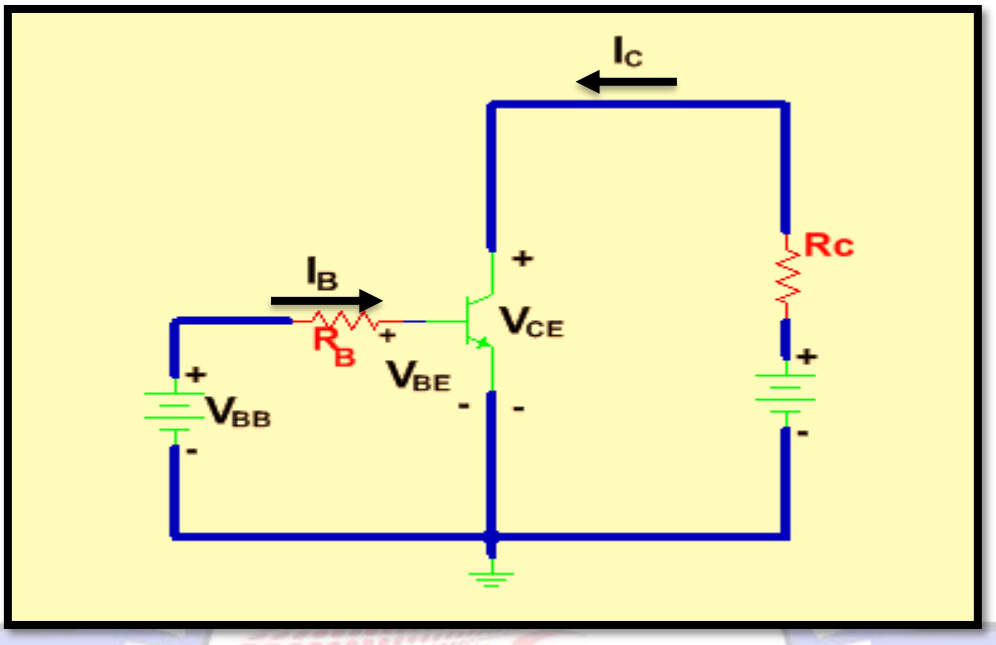

Figure 5: Test Circuit used to generate the Common Emitter Input and Output Characteristics

Fig.5 shows a common emitter circuit that can be used to generate the input and output characteristic curves. The purpose of RB in this circuit is to limit the base current to a safe level.

- **Transistor h-parameters**

In order to analyze transistor amplifier operation, an AC small signal model for the BJT is required. The most widely used equivalent circuit model to describe the transistor behavior at low and mid-band frequencies is the h-parameter model. For the common emitter configuration, when the transistor is considered as a linear two port network, the input small signal AC voltage ($v_{be}$) and the output small signal AC current ($i_c$) can be expressed in terms of the input current ($i_b$) and output voltage ($v_{ce}$) by the following equations:

$$v_{be} = h_{ie}.i_b + h_{re}.v_{ce}$$
$$i_c = h_{fe}.i_b + h_{oe}.v_{ce}$$

The common emitter hybrid parameters in equation 4 are defined as:

$h_{ie}$= input resistance $= \frac{v_{be}}{i_b}\Big|_{v_{ce}=0}$

$h_{re}$= reverse transfer voltage ratio $=\frac{v_{be}}{v_{ce}}\Big|_{i_{b=0}}$

$h_{fe}$= forward transfer current ratio $=\frac{i_c}{i_b}\Big|_{v_{ce=0}}$

$h_{oe}$= output conductance $=\frac{i_c}{v_{ce}}\Big|_{i_{b=0}}$

The unit of $h_{ie}$ is the Ohm, and that of $h_{oe}$ is the Siemens, while hfe and hre are unit-less. This versatility in the units is the reason behind the name of the hybrid parameters.

Fig.6 shows the small-signal AC equivalent circuit of the transistor in the common emitter configuration.

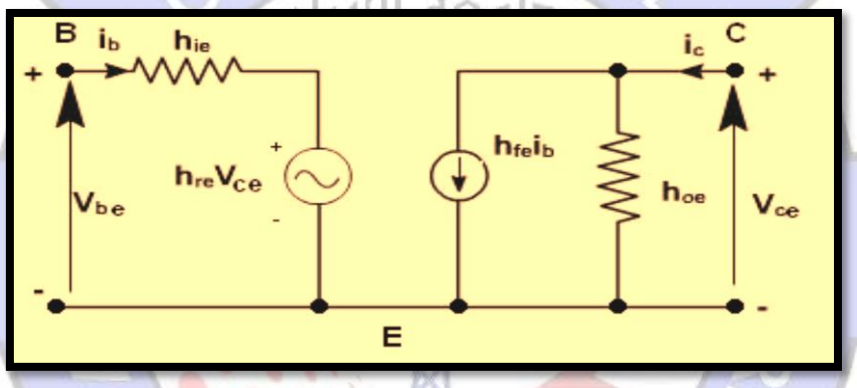


Figure 6: Common Emitter Transistor Hybrid Equivalent Circuit Model

The h-parameters of the transistor can be determined graphically from its input and output characteristics. The parameters $h_{ie}$ and hre are determined from the input (or base) characteristics, while the parameters $h_{fe}$ and $h_{oe}$ are obtained from the output (or collector) characteristics.

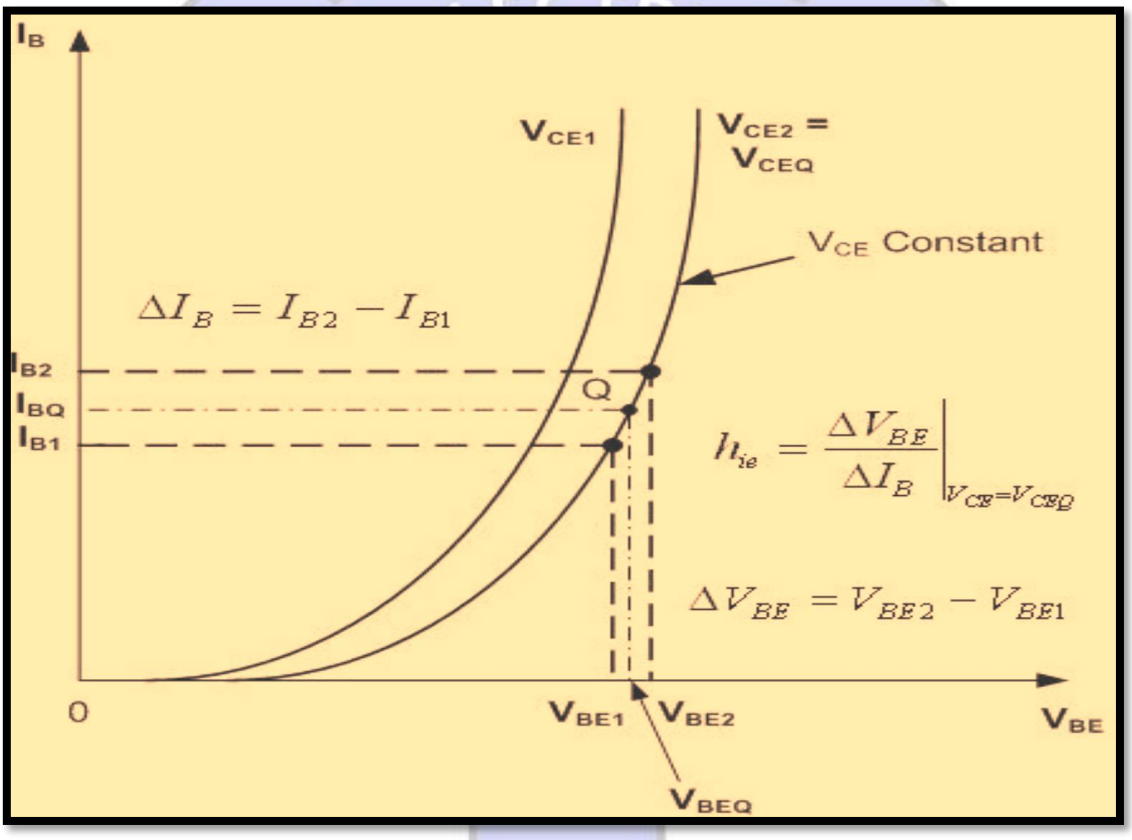

Figure 7: Graphical Determination of $h_{ie}$ from the Input Characteristics

Fig.7 presents the method of finding the input resistance $h_{ie}$ graphically at the specified Q-point of the transistor. It should be noted that h-parameters depend on the specific operating point (Q-Point) of the transistor. As observed from the figure, $h_{ie}$ is determined from the equation:

$$h_{ie} = \frac{\Delta V_{BE}}{\Delta I_B}\Big|_{V_{CE=const.}}$$

The small increments $\Delta I_B$ and $\Delta V_{BE}$ should be taken around the Q-point as depicted in Fig.7.

The parameter $h_{re}$ can also be obtained from the input characteristics as shown in Fig.8. In this case:

$$h_{re} = \frac{\Delta V_{BE}}{\Delta V_{CE}} \Big|_{I_{B=const.}}$$

The base current $I_B$ should be taken as the Q-point operating value $I_{BQ}$. The parameter $h_{re}$ is very low and can be ignored in most practical cases.

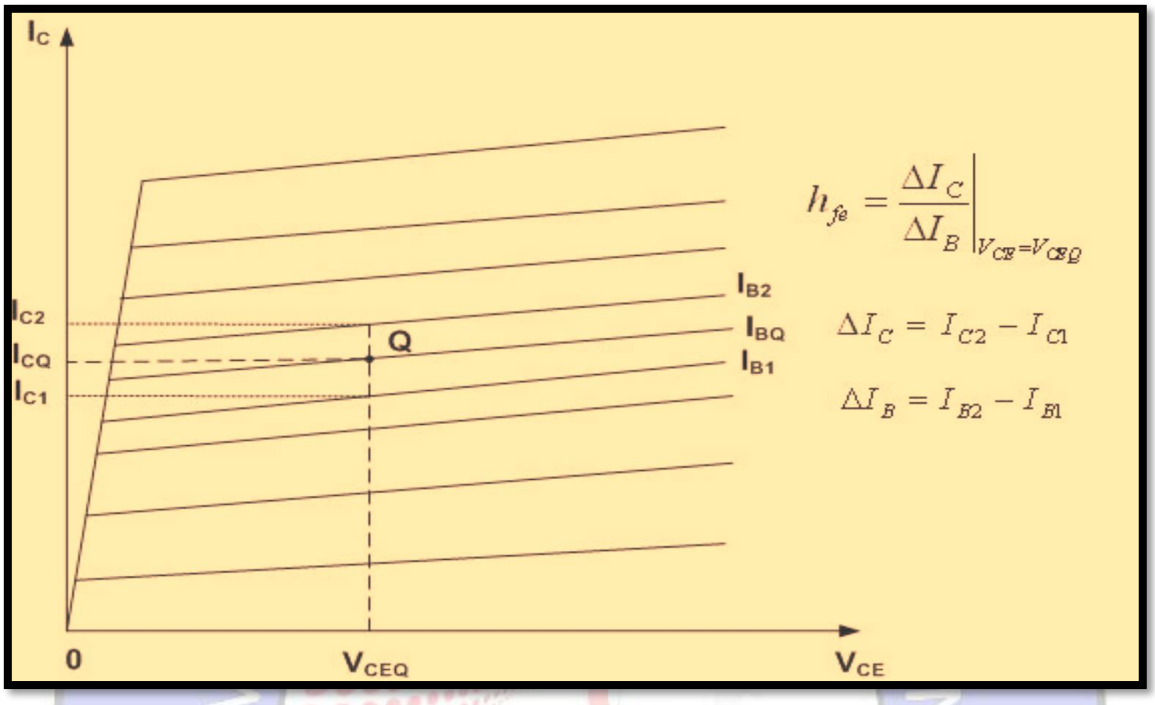

Figure 9: Graphical Determination of $h_{fe}$ from the Output Characteristics

The small signal current gain $h_{fe}$ can be determined from the output characteristics of the transistor as shown in Fig.9. As shown from this figure, $h_{fe}$ can be found from:

$$h_{fe} = \frac{\Delta I_C}{\Delta I_B} \Big|_{V_{CE=const.}}$$

Actually, $h_{fe}$ represents the AC beta of the transistor:

$$h_{fe} = \beta_{ac}$$

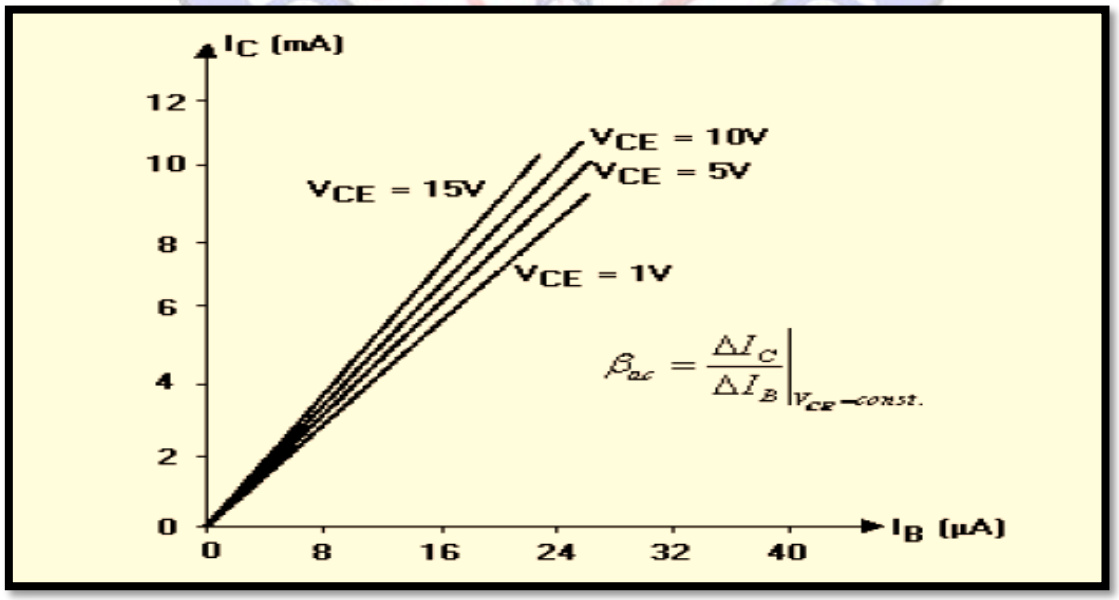

Figure 10: $I_C$ versus $I_B$ for a Typical Transistor in the Active Region

If $I_C$ is plotted against $I_B$ for a given $V_{CE}$, then an approximate linear relation can be obtained in the active region of the transistor as shown in Fig.10.

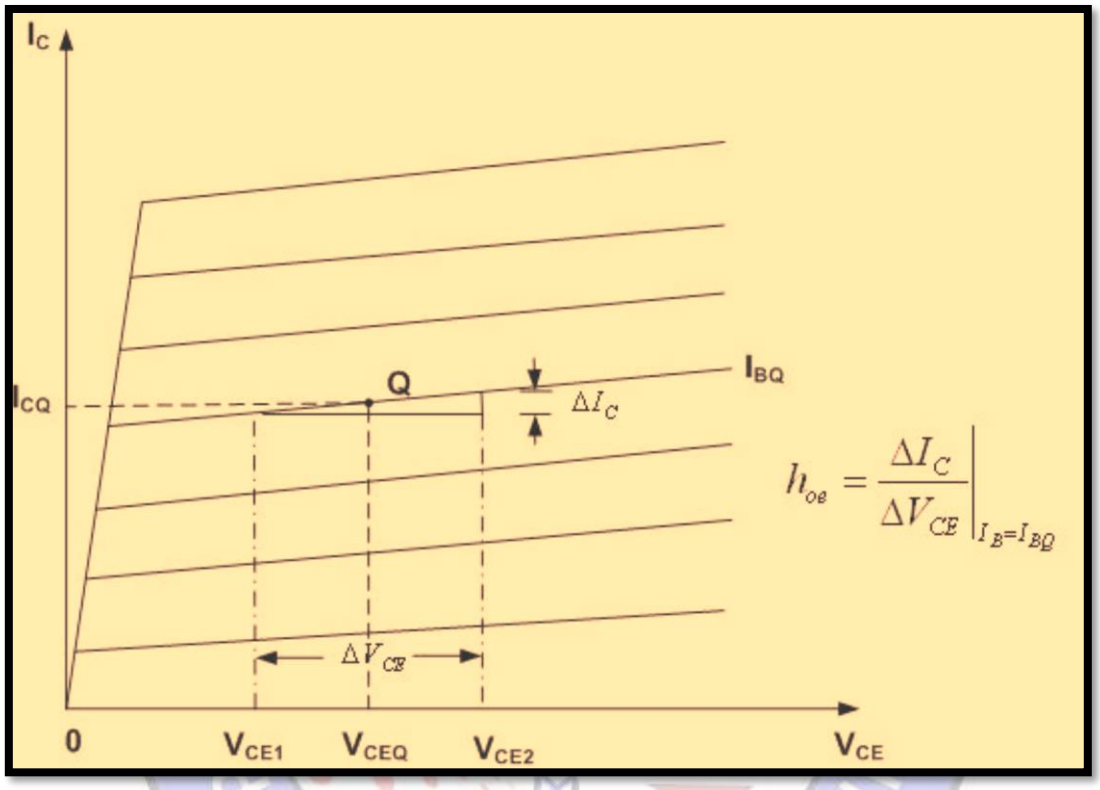

Figure 11: Graphical Determination of hoe from the Output Characteristics

The output conductance $h_{oe}$ can also be gotten from the output characteristics of the transistor at a specific Q-point as shown in Fig.11. In this case:

$$h_{oe} = \frac{\Delta I_C}{\Delta V_{CE}} \Big|_{I_{B=const.}}$$

## Procedure

1.

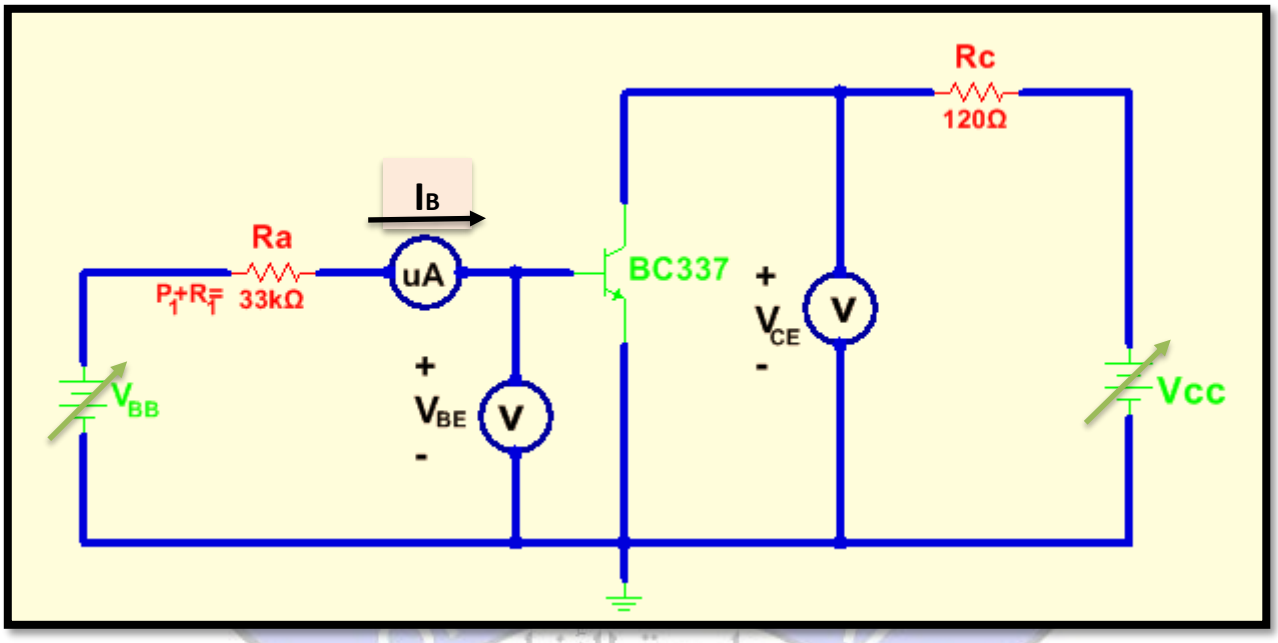

Figure 12: Transistor Test Circuit Used to obtain the Input Characteristics

Connect the common emitter test circuit shown in Fig.12. Try to identify the leads of the BC337 transistor correctly. It is built in a M90 package as depicted in Fig.12.
2. Set $V_{CE} = 0V$, and increase the base current $I_B$ in several steps from 0 to 100µA by varying the DC supply voltage $V_{BB}$, and record $V_{BE}$ in each step as shown in Table-1.
3. Reduce $V_{BB}$ to 0V and set $V_{CE} = 5V$ by adjusting the DC power supply $V_{CC}$. Increase $I_B$ from 0 to 100µA (by slowly increasing $V_{BB}$) in several steps and record $V_{BE}$. $V_{CE}$ should be kept constant at 5V in each step by adjusting $V_{CC}$.

| $V_{CE} = 0V$ | | $V_{CE} = 5V$ | |
|---|---|---|---|
| $I_B(\mu A)$ | $V_{BE(V)}$ | $I_B(\mu A)$ | $V_{BE}(V)$ |
| **0** | | 0 | |
| **10** | | 10 | |
| **20** | | 20 | |
| **30** | | 30 | |
| **40** | | 40 | |
| **50** | | 50 | |
| **60** | | 60 | |
| **70** | | 70 | |
| **80** | | 80 | |
| **90** | | 90 | |
| **100** | | 100 | |

Table-1: Recorded Data for the Transistor Input Characteristics

4.

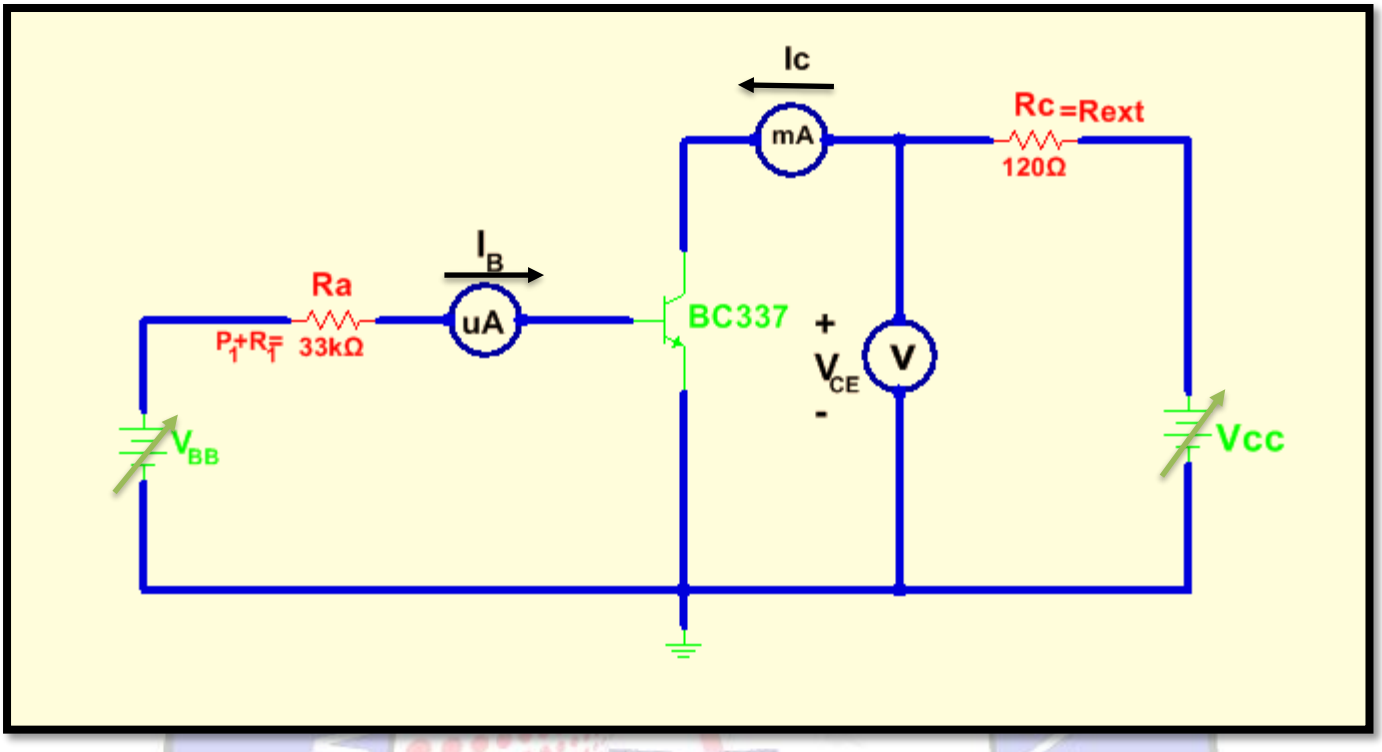

Figure 13: Transistor Test Circuit Used to obtain the Output Characteristics

Connect the circuit shown in Fig.13 to obtain the output characteristics of the transistor.

5. Start with both power supplies set to 0V. Slowly increase $V_{BB}$ until $I_B = 20\mu A$. Now slowly increase $V_{CC}$ in several steps and record $V_{CE}$ and $I_C$ in each step as shown in Table-2.
6. Repeat step 5 for base current values of 40µA, and 60µA respectively. Record data as illustrated in Table-2.

| $I_B(\mu A)$ =20 | | $I_B(\mu A)$ =40 | | $I_B(\mu A)$ =60 | |
|---|---|---|---|---|---|
| $V_{CE(V)}$ | $I_C$ (mA) | $V_{CE(V)}$ | $I_C$ (mA) | $V_{CE(V)}$ | $I_C$ (mA) |
| 0 | | 0 | | 0 | |
| 0.1 | | 0.1 | | 0.1 | |
| 0.2 | | 0.2 | | 0.2 | |
| 0.4 | | 0.4 | | 0.4 | |
| 0.6 | | 0.6 | | 0.6 | |

| 0.8 | | 0.8 | | 0.8 | |
|---|---|---|---|---|---|
| 1 | | 1 | | 1 | |
| 3 | | 3 | | 3 | |
| 5 | | 5 | | 5 | |
| 8 | | 8 | | 8 | |
| 10 | | 10 | | 10 | |

Table-2: Recorded Data for the Transistor Output Characteristics

## Discussion

1. From the obtained data in Table-1, plot the input characteristic curves of the transistor.
2. Sketch the three output characteristic curves of the transistor from the results obtained in Table-2.
3. Find the *h-parameters* of the transistor at $I_B = 40\mu A$ and $V_{CE} = 5V$ from the plotted input and output characteristics.
4. Use the plotted characteristic curves to determine the DC current gain $\beta_{dc}$ for the transistor at $V_{CE} = 3.0V$ and base current of 20μA, 40μA, and 60μA respectively. Repeat for $V_{CE} = 5.0V$. Tabulate your results as illustrated in Table-3 below.
5. Does the experimental data indicate that $\beta_{dc}$ is constant at all points? Does this have any effect on the linearity of the transistor? What effect would a higher $\beta_{dc}$ have on the characteristic curves you measured?
6. What is the maximum power dissipated in the transistor for the data taken in the experiment?
7. Show that the DC alpha of the transistor is given by: 1+

$$\alpha_{dc} = \frac{\beta_{dc}}{\beta_{dc} + 1}$$

   Compute $\alpha_{dc}$ for your transistor at $V_{CE} = 5.0V$ and $I_B = 40\mu A$.

8. What value of $V_{CE}$ would you expect if the base terminal of the transistor is opened? Explain your answer.